PHYSICS 1210-02 Final Exam
University of Wyoming
11 December 2013

This test is open-note and closed-book. Calculators are permitted but computers are not. No collaboration, consultation, or communication with other people (other than the administrator) is allowed by any means, including but not limited to verbal, written, or electronic methods. Sharing of materials including calculators is prohibited. Any notes used must be turned in with this exam.

If you have a question about the test, please raise your hand. Please do not open this test booklet until everyone has received a booklet and the test administrator has indicated for you to begin. While you are waiting, make sure that your name is written clearly at the top of the first page.

Please write directly on the exam and attach other sheets of work if necessary. Multiple-choice problems have only one correct answer. You may choose to circle two answers on a multiple-choice problem and, if one of them is correct, receive half credit. Circle three and if one is correct, 1/3 credit, etc.

For worked problems, be complete and show all work, beginning with diagrams and fundamental, general equations used. Circle your final answer for each part of each worked problem.

Kinematics

$$v_{avg} = \frac{x_2 - x_1}{t_2 - t_1} = \frac{\Delta x}{\Delta t} \qquad \vec{v} = \frac{d\vec{r}}{dt} \qquad a_{avg} = \frac{v_2 - v_1}{t_2 - t_1} = \frac{\Delta v}{\Delta t} \qquad \vec{a} = \frac{d\vec{v}}{dt}$$

$$x_1 = x_0 + v_0 t + \tfrac{1}{2}at^2 \qquad v_1 = v_0 + at \qquad v_1^2 = v_0^2 + 2a(x_1 - x_0) \qquad a_{rad} = \frac{v^2}{R} = \frac{4\pi^2 R}{T^2}$$

$$\sum \vec{F} = m\vec{a} \qquad \vec{w} = m\vec{g} \qquad f_s \le \mu_s N \qquad f_k = \mu_k N \qquad f = kv \qquad f = Dv^2 \qquad f_{spring} = -kx$$

Momentum/Impulse

$$\vec{p} = m\vec{v} \qquad J = \Delta(mv) = F\Delta t \qquad \vec{F} = \frac{d\vec{p}}{dt} \qquad x_{cm} = \frac{\sum m_i x_i}{\sum m_i}$$

Work/Energy

$$W = \vec{F}\cdot\vec{s} = Fs\cos\theta \qquad K_1 + U_1 + W_{other} = K_2 + U_2 \qquad P = \frac{\Delta W}{\Delta t} = \vec{F}\cdot\vec{v}$$

$$W = \Delta K \qquad K = \tfrac{1}{2}mv^2 \qquad U_{spring} = \tfrac{1}{2}kx^2 \qquad U_{grav} = mgy \qquad F = -\frac{dU}{dx}$$

Angular Motion

$$\theta_1 = \theta_0 + \omega_0 t + \tfrac{1}{2}\alpha t^2 \qquad \omega_1 = \omega_0 + \alpha t \qquad \omega_1^2 = \omega_0^2 + 2\alpha(\theta_1 - \theta_0)$$

$$\omega = \frac{d\theta}{dt} \qquad \alpha = \frac{d\omega}{dt} \qquad s = r\theta \qquad v = r\omega \qquad a_{tan} = r\alpha \qquad a_{rad} = \omega^2 r \qquad 2\pi = 360^\circ$$

$$I = \sum_i m_i r_i^2 \qquad I = I_{cm} + Md^2 \qquad \vec{\tau} = \vec{r}\times\vec{F} = rF\sin\phi \qquad \vec{\tau} = \frac{d\vec{L}}{dt} \qquad \sum\vec{\tau} = I\vec{\alpha} \qquad W = \tau\Delta\theta$$

$$K_{rot} = \tfrac{1}{2}I\omega^2 \qquad K_{tot} = \tfrac{1}{2}mv_{cm}^2 + \tfrac{1}{2}I_{cm}\omega^2 \qquad \vec{L} = \vec{r}\times\vec{p} = rmv = I\omega \qquad \Delta L = \tau\Delta t \qquad \text{power} = \tau\omega$$

$g = 9.8$ m/s^2
1 radian = 57.3°
1 mile = 1.609 km
1 m = 39.37 in = 3.28 ft
$\rho_{water} = 1000$ kg/m^3
$\rho_{ice} = 920$ kg/m^3
$\rho_{air} = 1.20$ kg/m^3
$G = 6.6743 \times 10^{-11}$ N-m^2/kg^2
$M_{Sun} = 1.99\times10^{30}$ kg
$M_{Earth} = 5.97\times10^{24}$ kg
$M_{Moon} = 7.35\times10^{22}$ kg
1 AU = 1.50×10^{11} m
$R_{Sun} = 6.96\times10^{8}$ m
$R_{Earth} = 6.37\times10^{6}$ m
$R_{Moon} = 1.74\times10^{6}$ m
Moon distance = 3.84×10^{8} m

Fluids

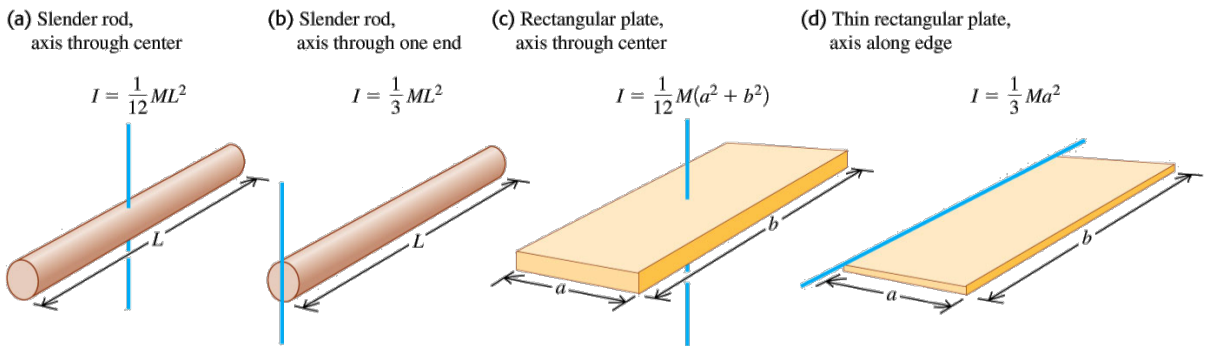

$$B = \rho V g \qquad p = \frac{dF_\perp}{dA}$$

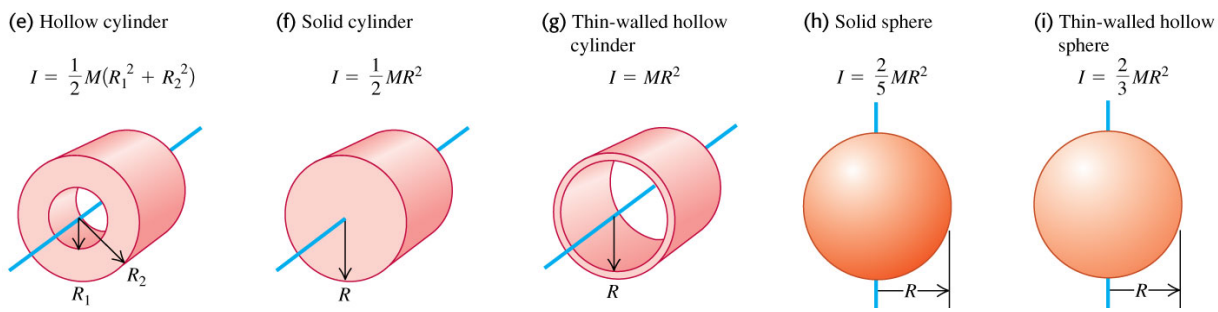

$$\frac{dV}{dt} = A_1 v_1 = A_2 v_2$$

$$\frac{dm}{dt} = \rho_1 A_1 v_1 = \rho_2 A_2 v_2$$

$$p_2 - p_1 = -\rho g(y_2 - y_1)$$

$$p_1 + \rho g y_1 + \tfrac{1}{2}\rho v_1^2 = p_2 + \rho g y_2 + \tfrac{1}{2}\rho v_2^2$$

Gravity

$G = 6.67\times10^{-11}$ N m^2/kg^2

$$F_g = \frac{GM_1M_2}{r^2} \qquad U_g = \frac{-GM_1M_2}{r}$$

$$v_{escape} = \sqrt{\frac{2GM_1}{r}}$$

$$v_{orbit} = \sqrt{\frac{GM_1}{r}}$$

$$T_{orbit} = \frac{2\pi r}{v_{orbit}} = 2\pi\sqrt{\frac{r^3}{GM_1}}$$

Periodic Motion

$$f = 1/T \qquad \omega = 2\pi f \qquad x = A\cos(\omega t + \phi) \qquad E = \tfrac{1}{2}mv^2 + \tfrac{1}{2}kx^2 = \tfrac{1}{2}kA^2$$

$$\omega = \sqrt{\frac{k}{m}}$$

Simple pendulum $\omega = \sqrt{\frac{g}{L}}$

Physical pendulum $\omega = \sqrt{\frac{mgd}{I}}$

Damped oscillations $x = Ae^{-(b/2m)t}\cos(\omega' t + \phi);\ \omega' = \sqrt{\frac{k}{m} - \frac{b^2}{4m^2}}$

Mechanical Waves

$$v = \lambda f \qquad y(x,t) = A\cos(kx - \omega t) \qquad k = \frac{2\pi}{\lambda} \qquad v = \frac{\omega}{k} \qquad I = \frac{P}{4\pi r^2} \qquad \frac{I_1}{I_2} = \frac{r_2^2}{r_1^2}$$

Waves on a string $v = \sqrt{\frac{F}{\mu}} \qquad f_1 = \frac{v}{2L} \qquad f_n = nf_1, (n = 1,2,3,\ldots) \qquad P_{av} = \tfrac{1}{2}\sqrt{\mu F}\,\omega^2 A^2$

Sound

$$p_{max} = BkA \qquad v = \sqrt{B/\rho} \qquad I = \frac{p_{max}^2}{2\rho v} = \frac{p_{max}^2}{2\sqrt{\rho B}} \qquad \beta = (10\text{ dB})\log\frac{I}{I_0}$$

Open pipe $f_n = \frac{nv}{2L}, (n = 1,2,3,\ldots)$

Closed pipe $f_n = \frac{nv}{4L}, (n = 1,3,5,\ldots)$

$f_{beat} = f_a - f_b \qquad f_L = \frac{v + v_L}{\ldots} f_S$

Name: _____

MULTIPLE CHOICE: Questions 1-11 are 5 points each.

1. To double the total energy of a mass-spring system oscillating in simple harmonic motion, the amplitude must increase by a factor of

   a. 16
   b. 4
   c. $2\sqrt{2}$
   d. 2
   e. $\sqrt{2}$
   f. $\sqrt[4]{2}$

2. A person swings on a swing. When the person sits still, the swing oscillates back and forth at its natural frequency. If, instead, the person stands on the swing, the natural frequency of the swing is

   a. greater.
   b. smaller.
   c. the same.

3. Two identical symmetric pulses of opposite amplitude travel along a stretched string and interfere destructively. Which of the following is/are true?

   a. When the two pulses interfere, the energy of the pulses is momentarily zero.
   b. There is an instant at which the string is completely straight.
   c. There is a point on the string that does not move up or down.
   d. There are several points on the string that do not move up or down.

Name: _____

4. Prof. Krabappel is delivering a physics lecture. Lisa is sitting 3m away in the front row, and Bart is sitting 30m away in the back row. How does the intensity of Prof. Krabappel's voice sound to Lisa as compared to Bart?

a. 1/100 the intensity.
b. 1/10 the intensity.
c. The same intensity.
d. 3 times the intensity.
e. 10 times the intensity.
f. 30 times the intensity.
g. 100 times the intensity.
h. 1000 times the intensity.
i. 10000 times the intensity.

5. A hollow ball and a solid ball of the same mass and radius initially have the same total kinetic energy when they start rolling up the same ramp of constant angle above the horizontal. Which of the following is true?

a. They both go the same height up the ramp before coming to a stop.
b. They both have the same moment of inertia.
c. They both started with the same translational speed.
d. They both reach the top of their maximum height at the same time.
e. They both started with the same angular speed.

6. On a day when there is no wind, you are moving toward a stationary source of sound waves. Compared to what you would hear if you were not moving, the sound that you hear has

a. the same frequency and the same wavelength.
b. the same frequency and a shorter wavelength.
c. the same frequency and a longer wavelength.
d. a lower frequency and the same wavelength.
e. a lower frequency and a shorter wavelength.
f. a lower frequency and a longer wavelength.
g. a higher frequency and the same wavelength.
h. a higher frequency and a shorter wavelength.
i. a higher frequency and a longer wavelength.

7. A uniform solid sphere rolls without slipping along a level surface. What fraction of its total kinetic energy is rotational, and what fraction is translational?

a. 1/3 rotational and 2/3 translational.
b. 2/3 rotational and 1/3 translational.
c. 1/5 rotational and 4/5 translational.
d. 4/5 rotational and 1/5 translational.
e. 2/5 rotational and 3/5 translational.
f. 3/5 rotational and 2/5 translational.
g. 2/7 rotational and 5/7 translational.
h. 5/7 rotational and 2/7 translational.
i. 1/2 rotational and 1/2 translational.

8. A fish bites at a baited hook and swims downward, pulling the fishing line and float down with it. As the fish pulls the float deeper below the surface, how does the inward pressure on the float change? How does the buoyancy force change?

a. The pressure increases.
b. The pressure does not change.
c. The pressure decreases.

9. In the scenario of the previous question, how does the upward force of buoyancy acting on the submerged float change as the fish pulls the float deeper under water?

a. The buoyancy force increases.
b. The buoyancy force does not change.
c. The buoyancy force decreases.

10.

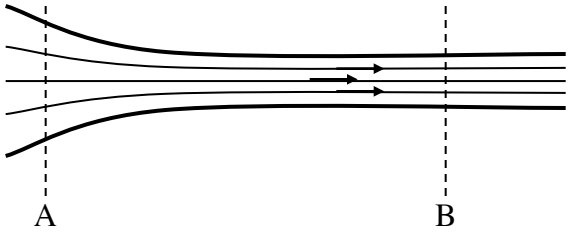

Water flows through a pipe with a narrowing radius, as shown in the diagram. Where is the pressure of the water the greatest?

a. At point A.
b. At point B.
c. It is the same at A and B.

11. The Kuiper Belt Object known as Pluto is about 1/5 the mass of Earth's Moon and averages about 40 times farther from the Sun than Earth's Moon. Compared to the average gravitational pull Earth's Moon exerts on the sun, how strong is the gravitational pull that Pluto exerts on the sun?

a. 5/40 the gravitational pull of Earth's Moon.
b. $1/(5\cdot 40)$ the gravitational pull of Earth's Moon.
c. $5/40^2$ the gravitational pull of Earth's Moon.
d. $1/(5^2\cdot 40^2)$ the gravitational pull of Earth's Moon.
e. $1/(5\cdot 40^2)$ the gravitational pull of Earth's Moon.
f. 40/5 the gravitational pull of Earth's Moon.
g. $1/(5^2\cdot 40)$ the gravitational pull of Earth's Moon.
h. $5^2/40$ the gravitational pull of Earth's Moon.
i. $5^2/40^2$ the gravitational pull of Earth's Moon.
k. $40^2/5$ the gravitational pull of Earth's Moon.

FREE RESPONSE: Questions 12-14 are 15 points each. Show all your work and clearly indicate your answer for each section.

12. You discover a new exoplanet orbiting a star that is 0.750 times the mass of the Sun, or 1.50×10^{30} kg. It completes one orbital period in 10 days, or 8.64×10^{5} s. Assuming the orbit is perfectly circular, what is the radius of its orbit in AU? (1 AU = 1.50×10^{11} m)

13. A stretchy cord of mass 10.0 g and unstretched length 2.00 m is tied to an immovable wall at one end. The other end is draped over a pulley 1.00 m from the wall, and then a 0.200 kg mass is attached. The cord has an elastic coefficient of k=5.00 kg/s^2.

a. [5 pts] What is μ (mass per length) of the stretched cord?

b. [5 pts] If the length of rope between the wall and the pulley is plucked like a guitar string, how long will it take for the wave pulse to travel from the wall to the pulley?

c.

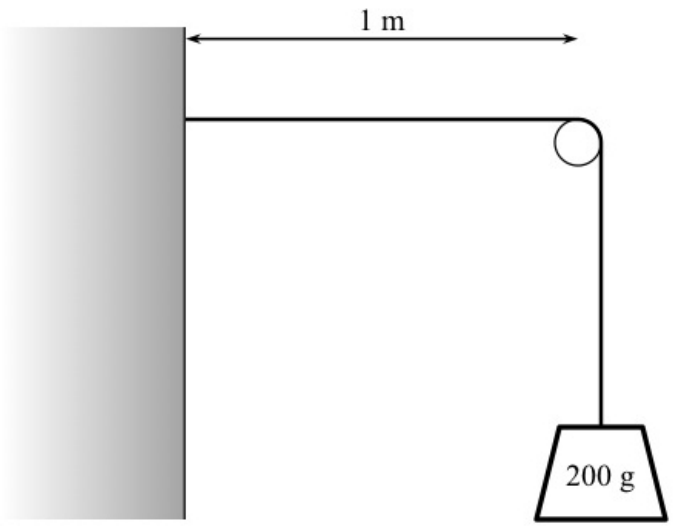

[5 pts] On the diagram, draw the appearance of the string if it is vibrating in the third harmonic (2nd overtone).

14. Dori, whose mass is 65 kg, climbs into an empty oak barrel of mass 60 kg. The barrel is sealed watertight and sent floating down a river. The barrel has an interior volume of 0.120 m^3, oak has a density of 770 kg/m^3, and river water has a density of 1000 kg/m^3.

Will the barrel sink or float?

If it floats, what percentage of the volume of the entire barrel will be above the water?

If it sinks, what minimum force must be applied to a rope attached to the barrel in order to raise it to the surface?